15th May 2020

Good morning Year 1 ☺

Well done for another week of hard work! If you think you have worked really hard this week then give yourself one of our special claps (marshmallow, ketchup, seal etc.) or make up your own! I hope you have a lovely weekend ☺

Phonics

Please practise reading your tricky words. Remember there are some tricky word games available for free on www.phonicsplay.co.uk
To sign in, use the username 'march20' and the password 'home'.
Now have a go at the Phonics Challenges 1 and 2 on the page below.

Reading

We are focussing on the book 'Wolf's New Friends' this week which is available on Purple Mash.
Today we are on chapter 5.
You will find this chapter, the quiz and some optional additional activities in your '2Dos' on Purple Mash.

Maths

Flash Back Friday

We are going to have a go at some 'Flash Back' Maths activities again today.

Please choose either the Bronze, Silver or Gold Maths Mat to complete from the pages below

Writing

Can you use some of the words from your phonics challenge to write 3 super sentences?
Make sure you remember your fab 5: capital letters, full stops, finger spaces, phonics for spellings and good letter formation.
Challenge: Include words containing the two different spellings in one sentence.

RE

How much can you remember from our Judaism topic? Watch the videos on the link below and ask an adult to help you read the text then have a go at activities 1 & 2.
https://www.bbc.co.uk/bitesize/articles/zf4grjb

Random Act of Kindness

Happy Friday!
Can you make everyone who is in your house smile?
Maybe you could tell a joke, give a compliment or help them out with a job.

Key Skills

I have uploaded the Number Bond Challenges to the Home Learning Tab. Please have a go at your next challenge. Remember to set a 5 minute timer and work independently.

Fun Fact of the day: According to the Guinness Book of World Records, "sixth sick sheik's sixth sheep's sick" is the toughest tongue twister.

Phonics

Learning Objective: To identify the different spellings for the 'ue' phoneme (sound).

Challenge 1: Read the words in the box below and write them under the correct grapheme. You can use the grid provided or simply write them in lists on a separate piece of paper.

Challenge 2: Think of your own words containing the 'ue' phoneme and write them under the correct grapheme.

threw	chew	clue
grew	blue	true

ue	ew

Please click on this link to find a video of me explaining the Phonics and Writing Challenges:
https://www.youtube.com/watch?v=bz2BG2cRkAk&feature=youtu.be

Year 1 Maths Activity Mat

Bronze

②

Section 1

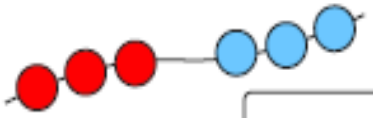

Write a number sentence to show how many beads there are altogether.

Section 2

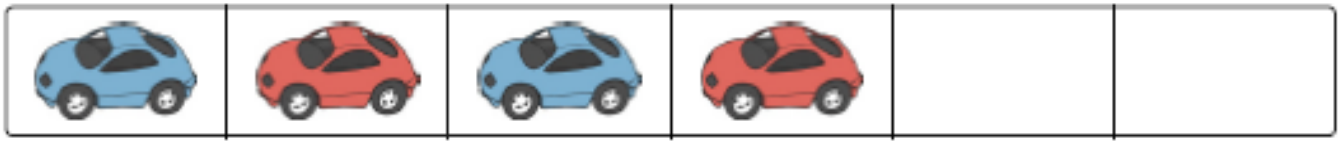

Draw and colour the next 2 cars in the pattern.

Section 3

If today is Monday, what is it tomorrow?

Put a circle around the correct day.

Tuesday Wednesday Sunday

Section 4

Imagine seeing 1 elephant at the zoo.

How many legs would you see?

Section 5

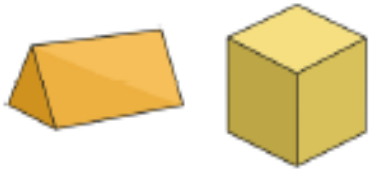

Draw lines to match the name and the shape.

cube

triangular prism

Section 6

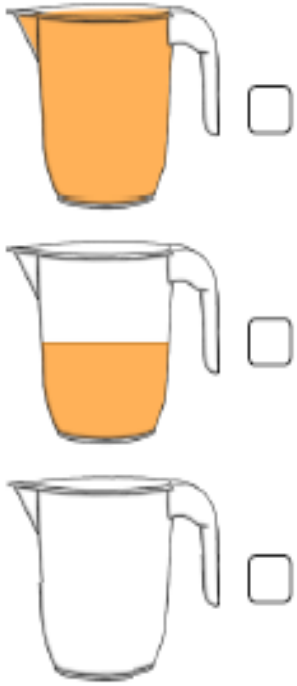

Which jug is full?
Tick the correct one.

Section 7

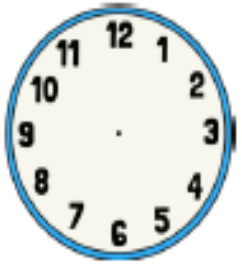

Make this clock show 4 o'clock.

Section 8

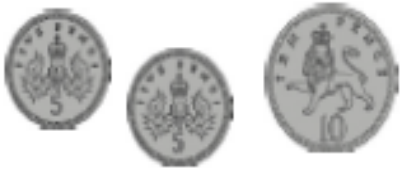

How much money is here?

Year 1 Maths Activity Mat

Silver

②

Section 1

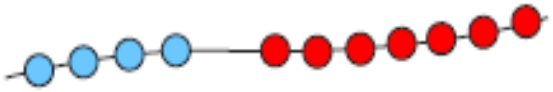

Write a number sentence to show how many beads there are altogether.

Section 2

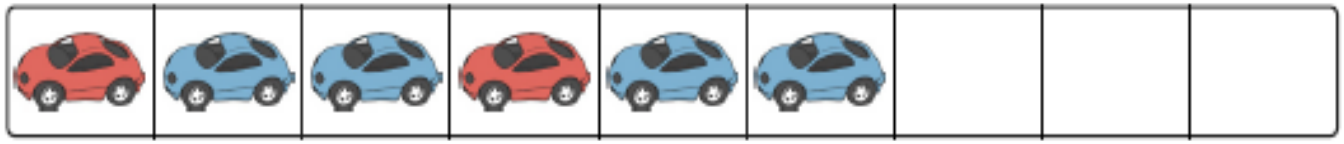

Draw and colour the next 2 cars in the pattern.

Section 3

If today is Tuesday, what is it tomorrow?

Put a circle around the correct day.

Monday Wednesday Thursday

Section 4

Imagine seeing 2 elephants at the zoo.

How many legs would you see?

Section 5

Draw lines to match the name and the shape.

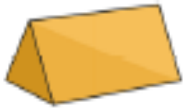

cube

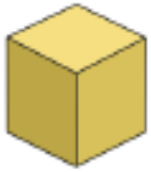

cuboid

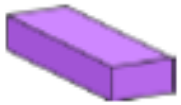

triangular prism

Section 6

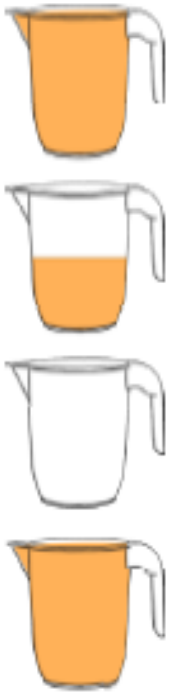

Which jug is empty?
Tick the correct one.

Section 7

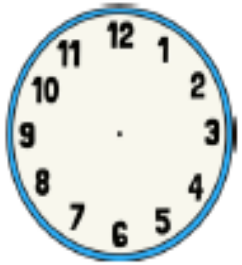

Make this clock show half past 4.

Section 8

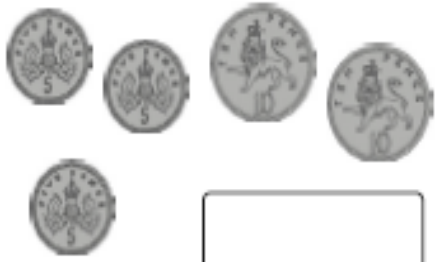

How much money is here?

Year 1 Maths Activity Mat

Gold

②

Section 1

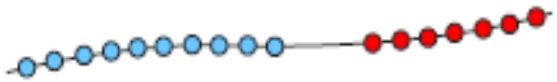

Write a number sentence to show how many beads there are altogether.

Section 2

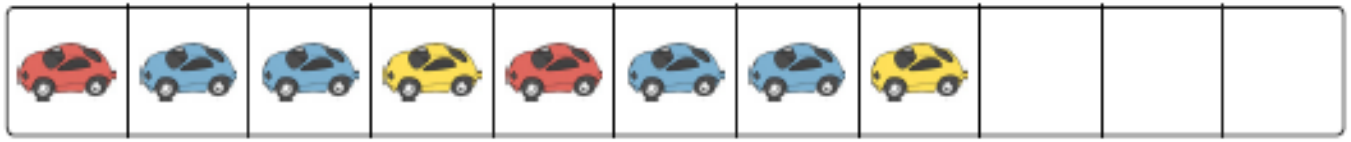

Draw and colour the next 3 cars in the pattern.

Section 3

If today is Tuesday, what day was it 2 days ago?

Put a circle around the correct day.

Wednesday Sunday Saturday

Section 4

Imagine seeing 3 elephants at the zoo.

How many legs would you see?

Section 5

Draw lines to match the name and the shape.

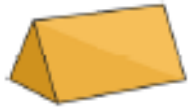

cube

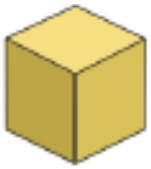

sphere

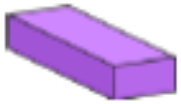

triangular prism

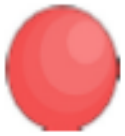

cuboid

Section 6

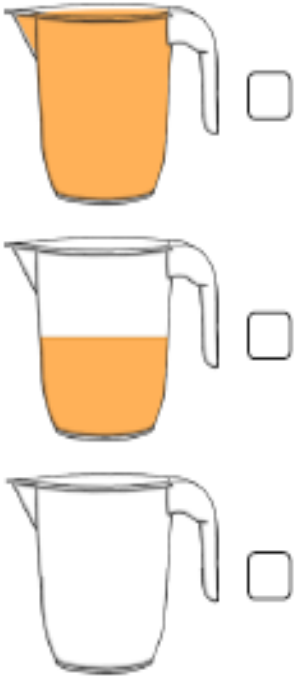

Which jug is half full?
Tick the correct one.

Section 7

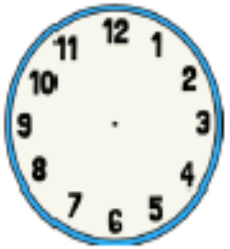

Make this clock show quarter past 8.

Section 8

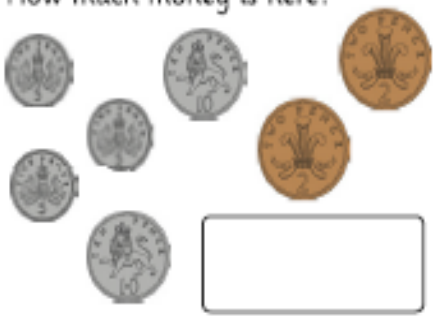

How much money is here?